Name _____ **Date** _____

Count up by tens, and write the numbers.

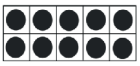	10
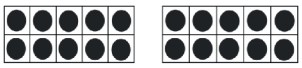	20
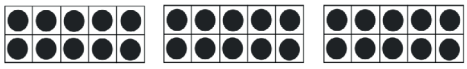	
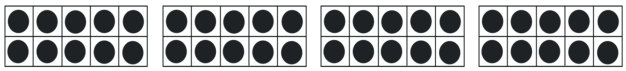	
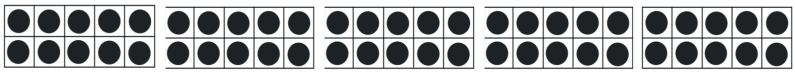	50
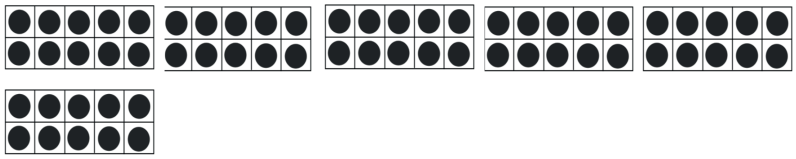	
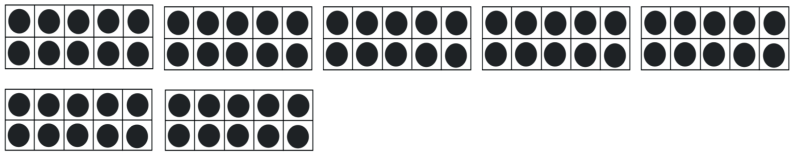	
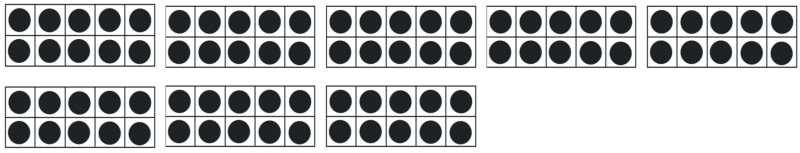	
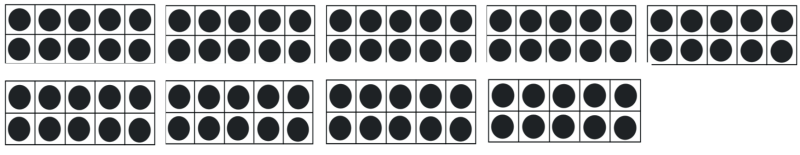	
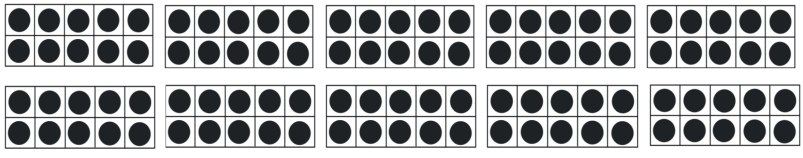	